Chapter 8 : Length

I. ✓ the long object and × the short object :

i) 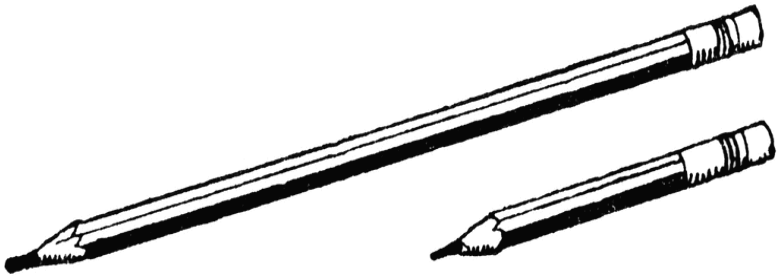

ii) 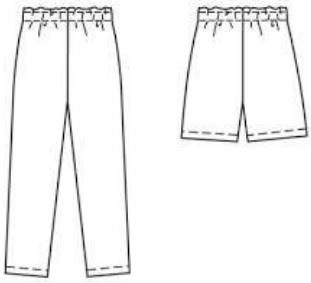

iii) 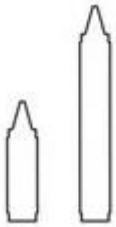

II.

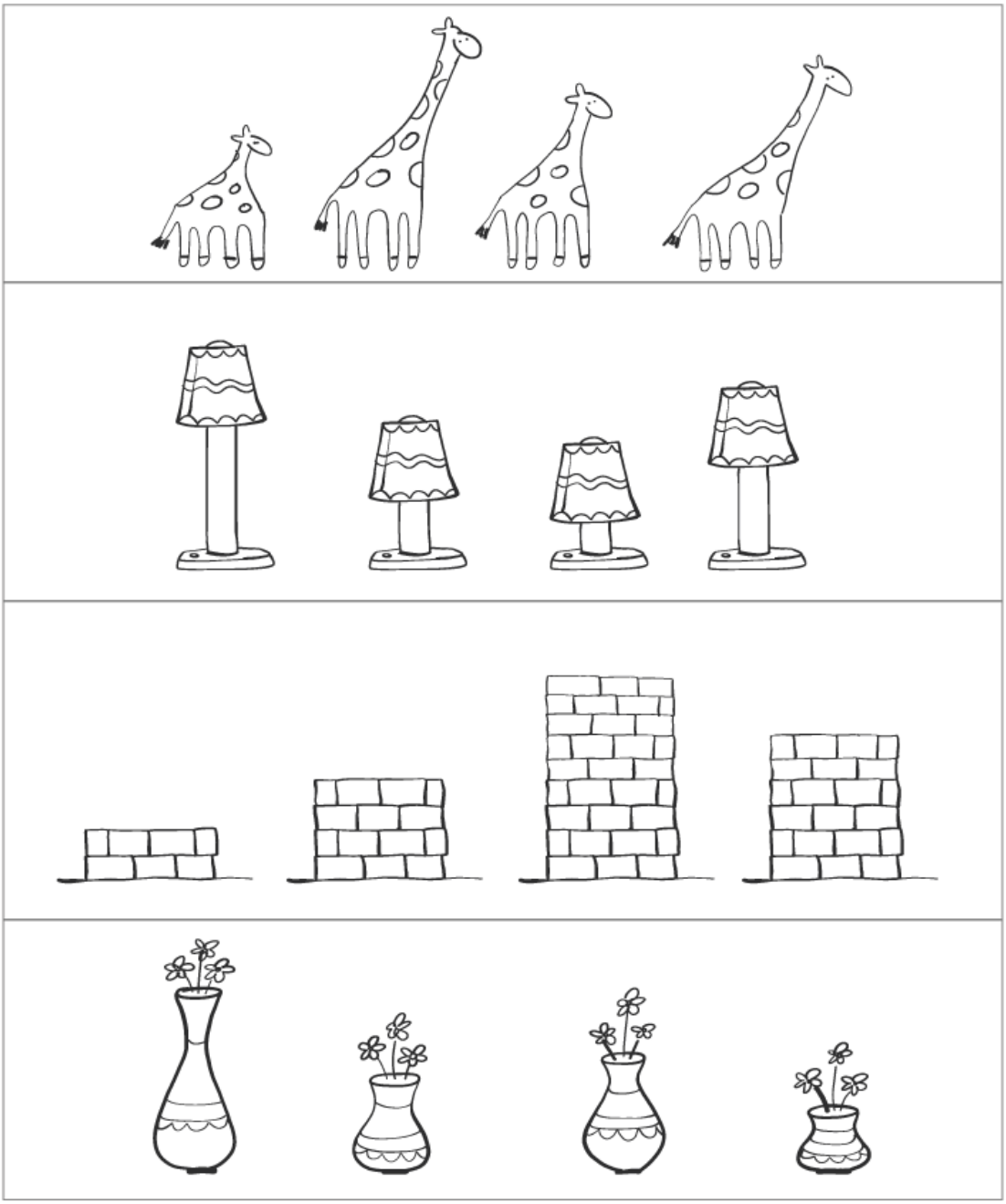

Colour the tallest with blue colour and shortest with yellow colour :

III.

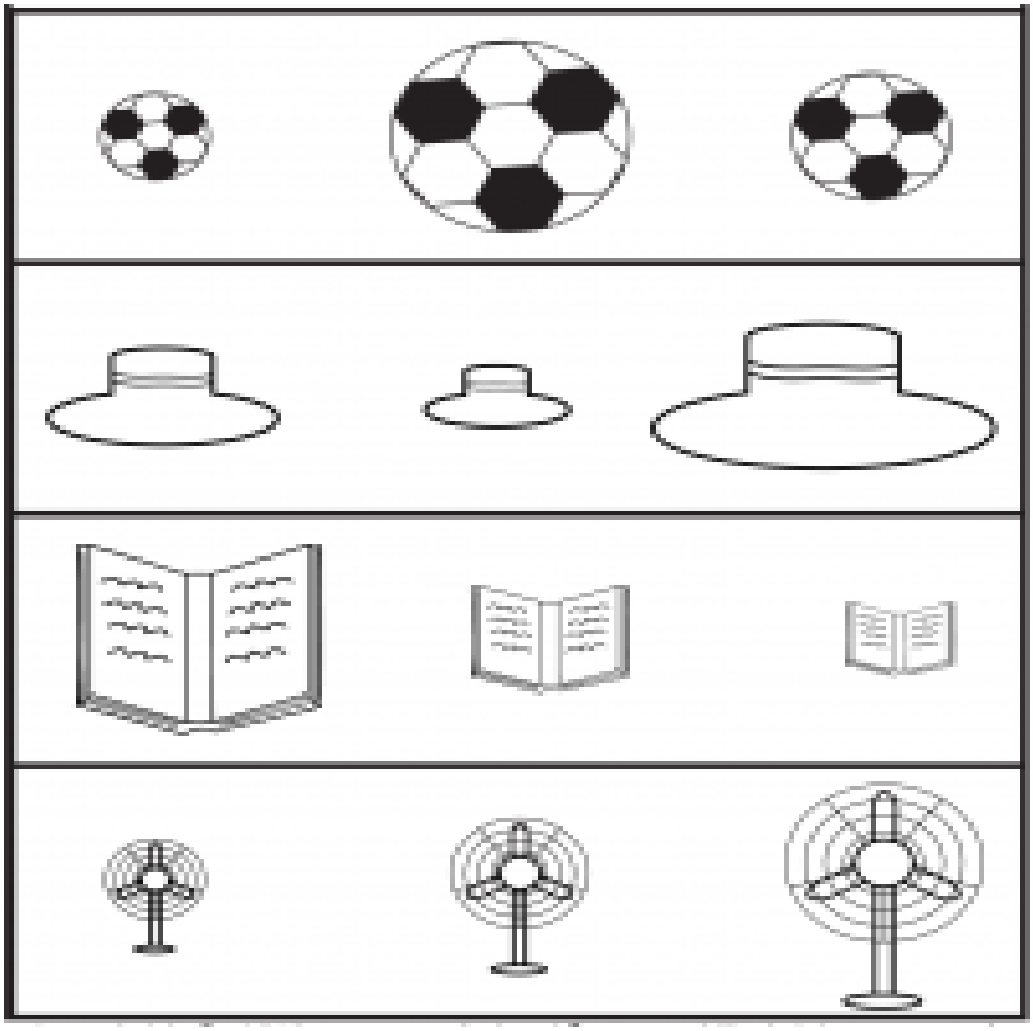

Circle the biggest object in each row:

IV.

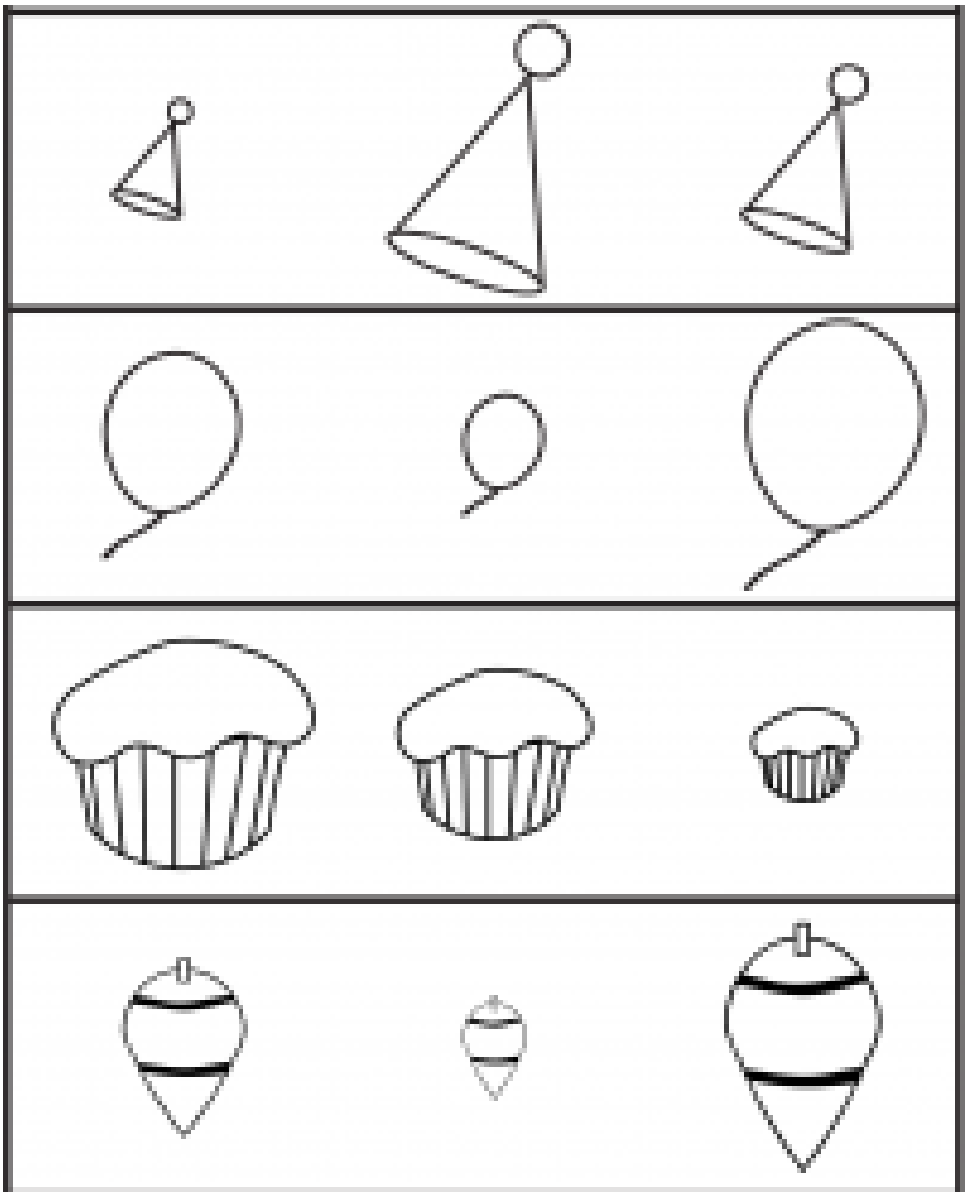

Circle the smallest object in each row:

V.

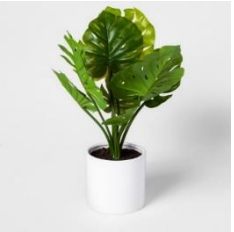

Check and write the length/height of the following:

1.

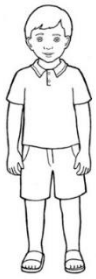

Height of the plant is _____ handspans.

2.

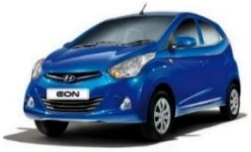

Height of your friend is _____ handspans.

3.

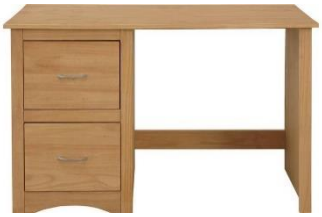

Length of the car is _____foot spans.

4. My desk is about _____cubits long.

VI. Fill in the blanks with the correct answer

1.The pencil is _____ 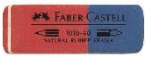 long.

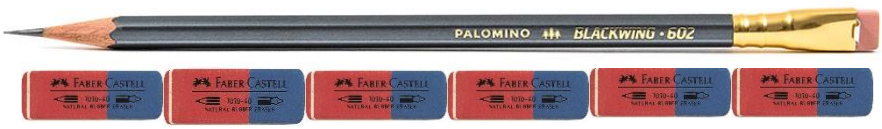

2.The crayon is _____ 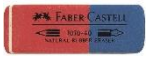 long.

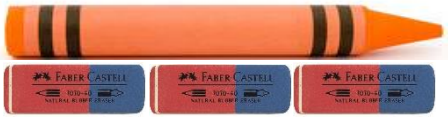

3.The Pencil box is _____ 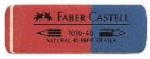 long.

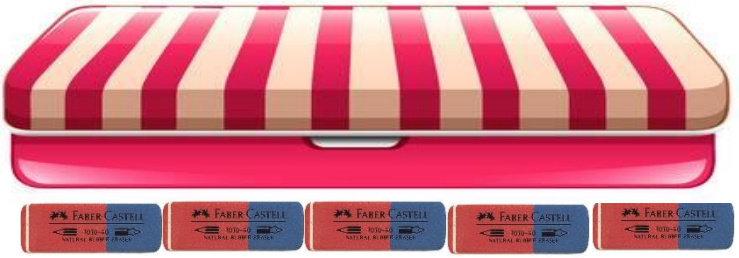

4.The tooth brush is _____ 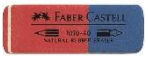 long

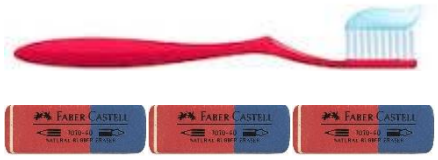