Chapter 14: Patterns

1.

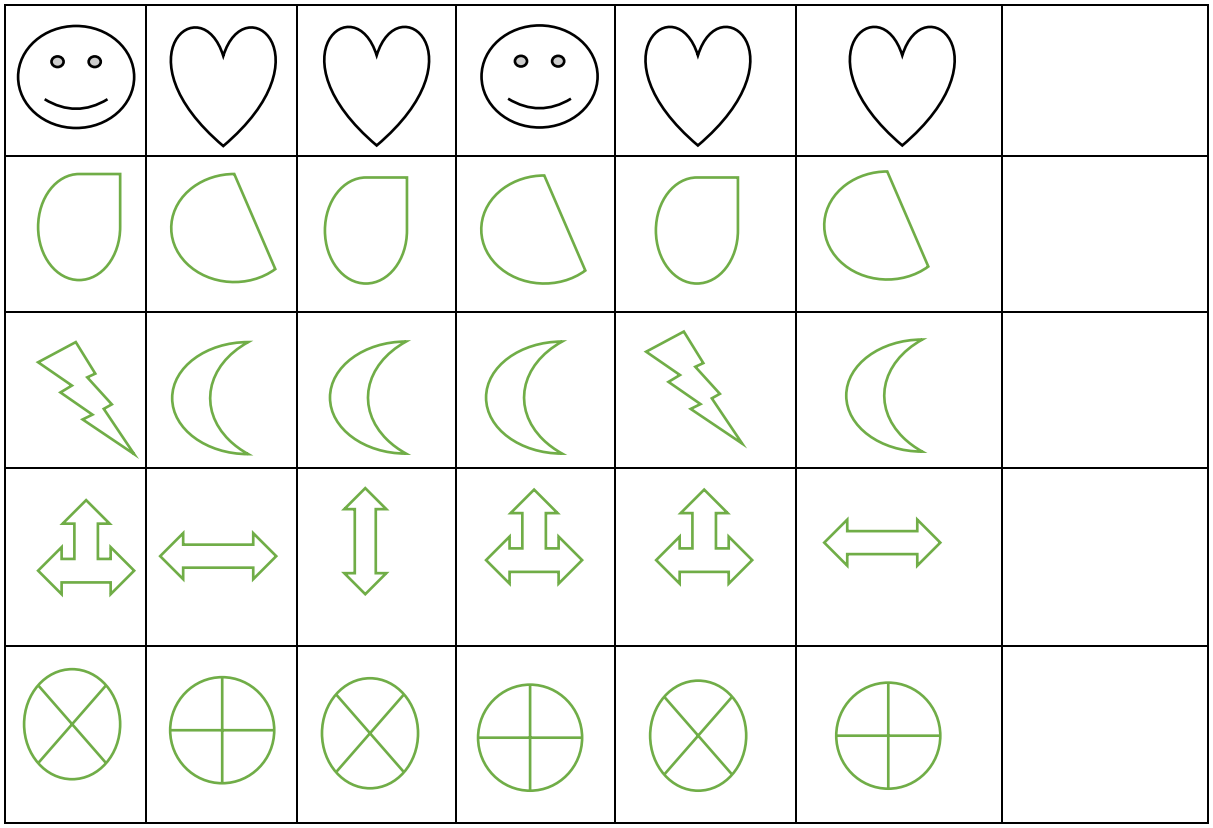

What comes next?

2.

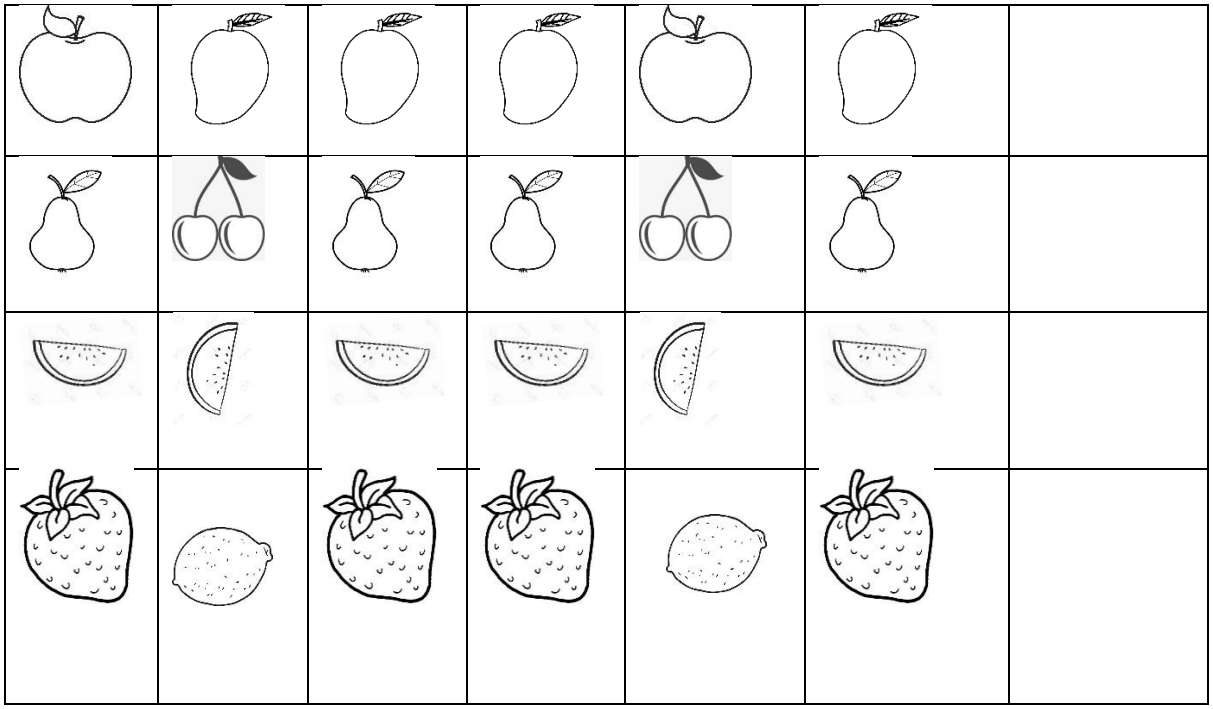

3.

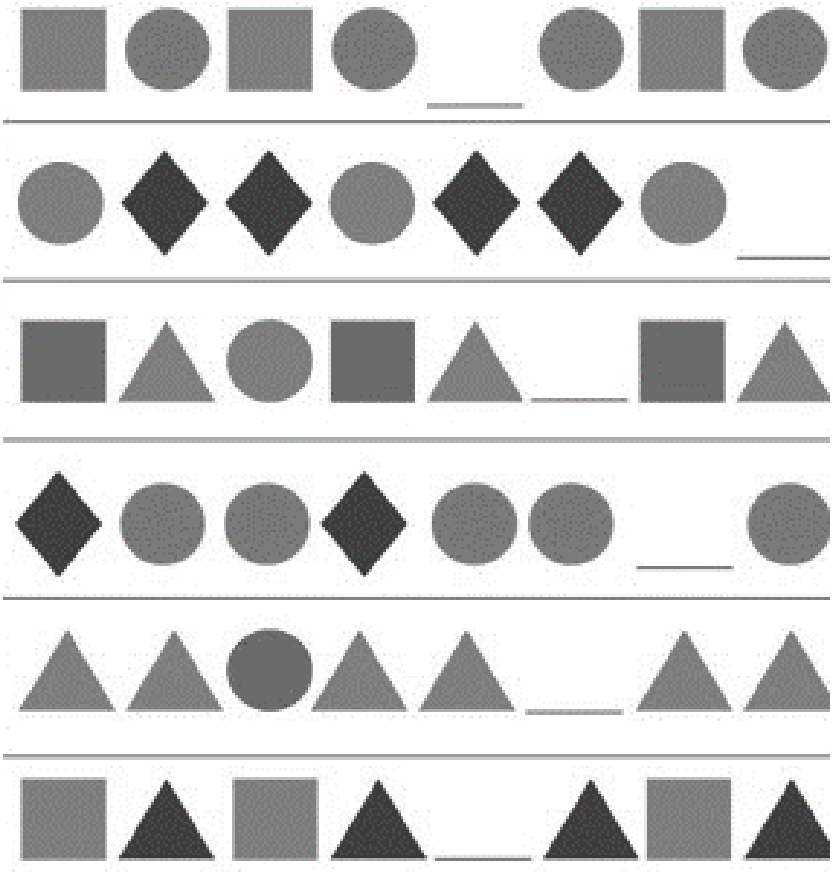

4.

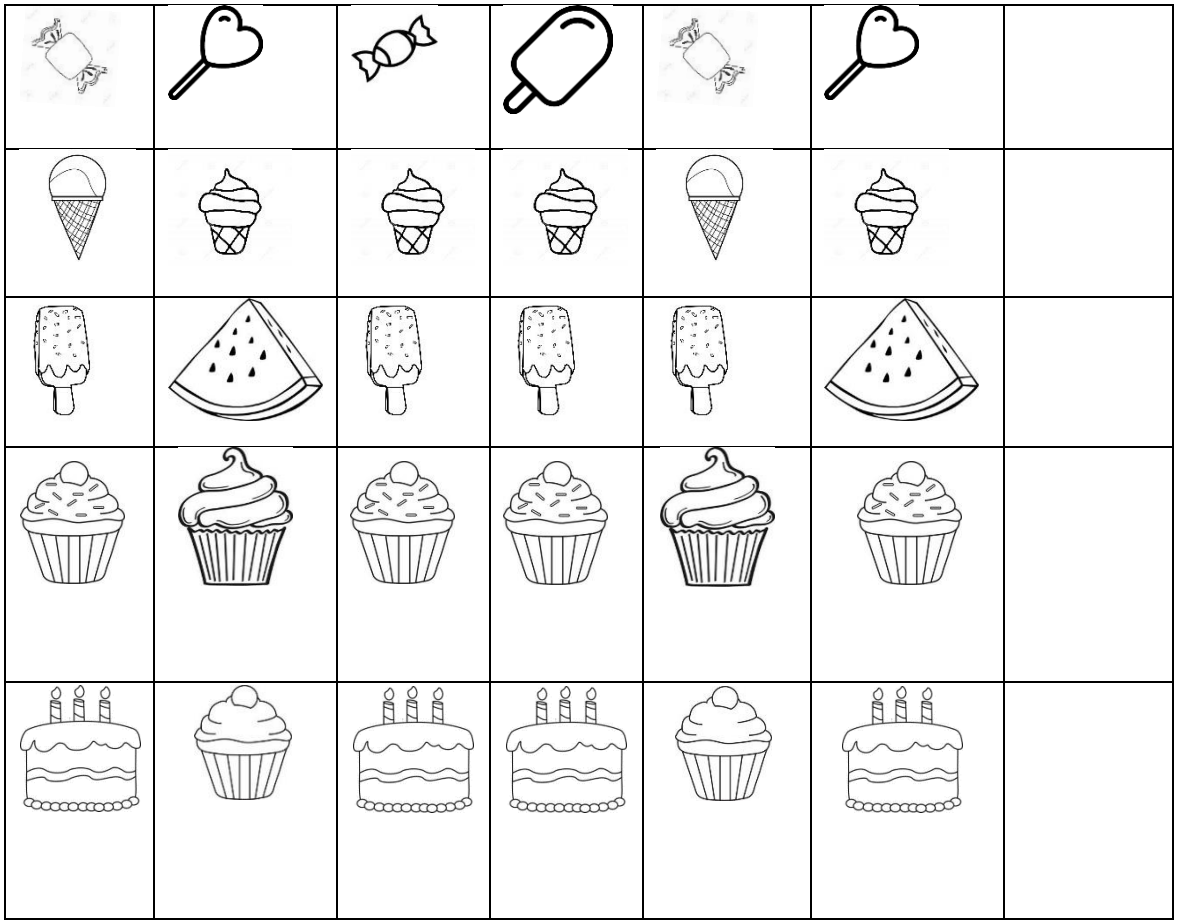

5.

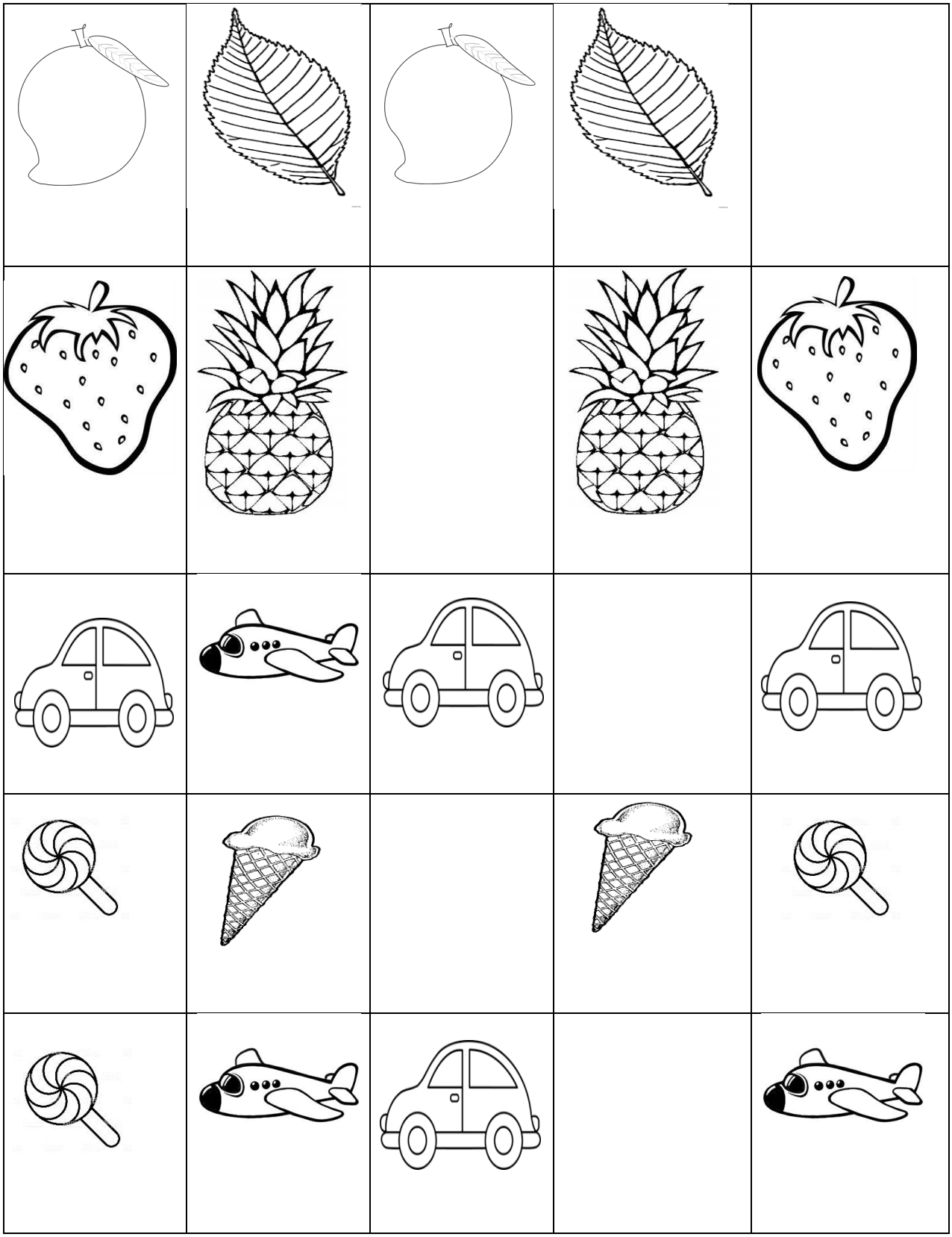

6.**Observe the following pattern and write the missing numbers.**

3	6		12

5		15	20

	20	30	